අධ්‍යාපන අමාත්‍යාංශය
கல்வி

අ. පො. ස. සාමාන්‍ය පෙළ විභාගය - උපකාරක සම්මන්ත්‍රණ මාලාව - 2022 (2023)
கல்விப் பொதுத் தராதரப் பத்திர)சாதாரண தர(ப் பரீட்சை- ஆதரவு கருத்தரங்கு தொடர் - 2022 (2023)
G. C. E. Ordinary Level Examination - Support Seminar Series - 2022 (2023)

සංගීතය (අපරදිග) I,II
சங்கீதம்(மேலைத்தேய) I,II
Music (Western) I,II

පැය තුනයි.
மூன்று மணித்தியாலம்
Three Hours

අමතර කියවීම් කාලය - මිනිත්තු 10 යි.
மேலதிக வாசிப்பு நேரம் 10 -நிமிடங்கள்
Additional Reading Time – 10 minutes

අමතර කියවීම් කාලය ප්‍රශ්න පත්‍රය කියවා ප්‍රශ්න තෝරා ගැනීමටත් පිළිතුරු ලිවීමේ දී ප්‍රමුඛත්වය දෙන ප්‍රශ්න සංවිධානය කර ගැනීමටත් යොදා ගන්න.

සැලකිය යුතුයි/**முக்கியம்**/**Notes :**

* **සියලු ම** ප්‍රශ්නවලට පිළිතුරු සපයන්න. මෙම පත්‍රය සඳහා ලකුණු 40ක් හිමි වේ.
  எல்லா வினாக்களுக்கும் விடை தருக.
  Answer **all** Questions.
* අංක **1** සිට **40** තෙක් ප්‍රශ්නවල, දී ඇති (1), (2), (3), (4) පිළිතුරුවලින් **නිවැරදි හෝ වඩාත් ගැළපෙන හෝ** පිළිතුර තෝරන්න.
  1 தொடக்கம் 40 வரையுள்ள ஒவ்வேடு வினாவிலும் (1), (2), (3), (4) என எண்ணிலப்பட்ட விடைகளில் தரியான அல்லது மிகப் பொருத்தமான விடையைத் தெரிவுசெய்க.
  From each of the questions 1 to 40, pick one of the alternatives (1), (2), (3), (4) which you consider is correct or most appropriate.
* **ඔබට සැපයෙන පිළිතුරු පත්‍රයේ එක් එක් ප්‍රශ්නය සඳහා දී ඇති කව අතුරෙන්, ඔබ තෝරාගත් පිළිතුරෙහි අංකයට සැසඳෙන කවය තුළ (X) ලකුණ යොදන්න.**
  உமக்கு வாலங்கப்படுள்ள விடைத்தாளில் இவ்வொரு வினாவுக்கும் உரிய வள்ளங்களில் உமது விடையின் இலக்கத்தை ஒத்த மட்டத்தினுள்ளே புள்ளடியை (X) இடுக.
  Mark a Cross (X) on the number corresponding to your choice in the answer sheet provided.
* එම පිළිතුරු පත්‍රයේ පිටුපස දී ඇති අනෙක් උපදෙස් ද සැලකිල්ලෙන් කියවා, ඒවා පිළිපදින්න.
  விடைத்தாளில் மறுபக்கத்தில் தரப்படுள்ள மற்றைய அறிவுறுத்தல்களையும் கவனமாக வாசித்து அவற்றைப் பின்பற்றுக.
  Further instructions are given on the back of the answer sheet. Follow them carefully.

1. Which of the following is the diatonic semitone below the given note? 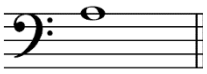

(1) 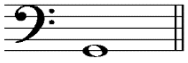 (2) 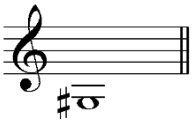 (3) 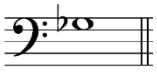 (4) 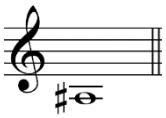

2. Which of the following is the suitable Time-Signature for the given rhythm? 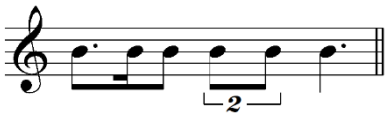

(1) $\frac{4}{8}$ (2) $\frac{3}{4}$ (3) $\frac{6}{8}$ (4) $\frac{9}{8}$

3. Which of the following accidentals should be used to raise the given note by a semitone? 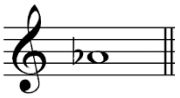

(1) ♯ (2) ♭ (3) ♮ (4) 𝄫

4.

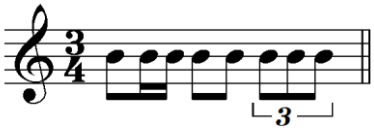

Which of the following is double the value of the given rhythmic pattern?

(1) 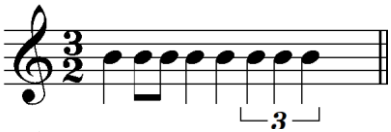

(2) 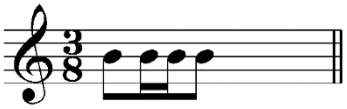

(3) 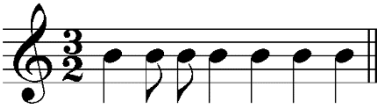

(4) 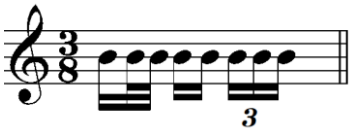

5. Which of the following is a secondary triad in Bb major?

(1) 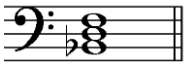 (2) 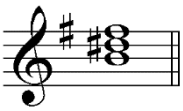 (3) 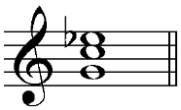 (4) 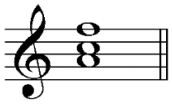

6. Which of the following is the key signature of B major?

(1) 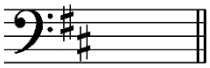 (2) 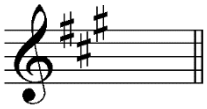 (3) 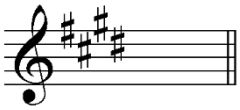 (4) 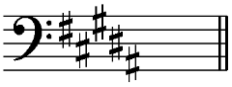

7. Which of the following is an inversion of a minor 7th?

(1) Major 2nd (2) Minor 2nd (3) Minor 3rd (4) Major 7th

8.

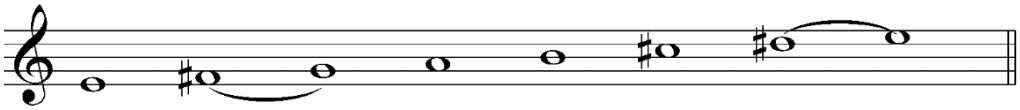

How would you describe the following scale?

(1) Whole tone (2) Melodic minor (3) Harmonic minor (4) Major scale

9. Which of the following is the leading note of C minor?

(1) A (2) A# (3) B (4) Bb

10. Which of the following notes is the second leger line above the stave in the Bass clef?

(1) D (2) E (3) F (4) G

11. Which of the following notes can be named only by two letter names enharmonically?

(1) A (2) A# (3) B (4) G#

12. Which of the following degrees will be three semitones apart in a Harmonic minor scale?

(1) 3rd and 4th degrees (2) 4th and 5th degrees

(3) 6th and 7th degrees (4) 7th and 8th degrees

13. Which of the following scales is associated with the given chord? 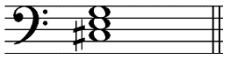

(1) D minor (2) F minor (3) E minor (4) G minor

14.

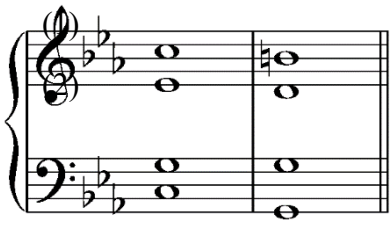

Which of the following is the suitable name for the cadence given below?

(1) Amen cadence in C minor (2) Perfect cadence in $C^{\#}$ minor

(3) Interrupted cadence in E^{b} (4) Imperfect cadence in C minor

15.

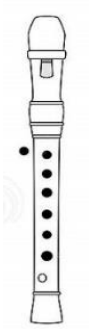

What would be the note played on the Descant/ Soprano Recorder in the given illustration?

(1) 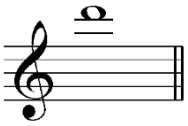

(2) 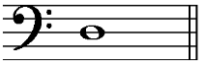

(3) 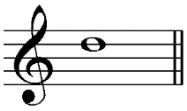

(4) 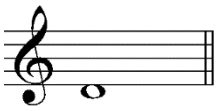

16. Which of the following instruments represents the Cat in Prokofiev's 'Peter and the Wolf'?

(1) String (2) Flute (3) Clarinet (4) Oboe

17. Which of the following is a transposing instrument?

(1) Oboe (2) Bassoon (3) Trumpet (4) Trombone

18. Which of the following combination of instruments is used in the rhythm section of a typical jazz band?

(1) Piano, Drums, Double Bass (2) Piano, Drum, Trumpet

(3) Guitar, Double Bass, Cornet (4) Piano, Double Bass, Flute

19. Which of the following pedals shifts the dampers away from the strings allowing the strings to vibrate freely even when the keys are not pressed anymore?

(1) Soft pedal (2) Sostenuto pedal (3) Una corda pedal (4) Sustaining pedal

20. Which of the following notes would sound if Middle C was played on the piccolo?

(1) 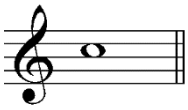

(2) 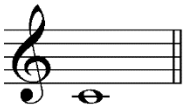

(3) 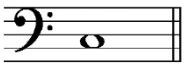

(4) 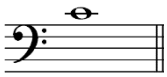

21. Which of the following describes the given ornament? 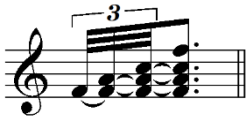

(1) Acciaccatura (2) Mordent (3) Arpeggio (4) Turn

22. Which of the following is another name for leaning note?

(1) Acciaccatura (2) Appoggiatura (3) Mordent (4)Turn

23.

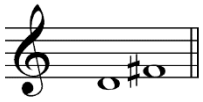

Which of the following accidentals is used to change the 2nd note of the given interval to a minor interval?

(1) Double Sharp (2) Double flat (3) flat (4) Natural

24. Which of the two Italian terms are similar in meaning?

(1) Andante – Vivace (2) Rubato – A tempo
(3) Decrescendo – Diminuendo (4) Presto – Allegro

25. Which of the following Italian terms describes the tempo of the song, "Do-Re-Me"?

(1) Largo (2) Vivace (3) Lento (4) Allegretto

26. What is the Raga and the Scale used to make the song "Sayonara" by the singer Anjaline Gunathilaka?

(1) Bhupali Raga, Pentatonic scale
(2) Bhupali Raga, C major scale
(3) Bilawal Raga, Pentatonic scale
(4) Bilawal Raga, C major scale

27. Which of the following is the **false** statement?

(1) SA is an Achala swara and MA is a Chala swara in Oriental notation.
(2) RI, GA, DHA, NI are the only notes that can be flattened in Oriental notation.
(3) Flat is named as Theewra and Sharp is named as Komala in Oriental notation.
(4) A bar is named as a 'Vibhaga' in oriental notation

28. Which of the following instrumentalists is a well-known Sri Lankan Violinist?

(1) Mahesh Denipitiya (2) Pradeep Ratnayake
(3) Naveen Fernando (4) Ananda Dabare

29. Which of the following types of Sri Lankan music has "Uruttuwa" in it?

(1) Nurthi (2 Nadagam (3) Prashasthi (4)) Folk Song

30.

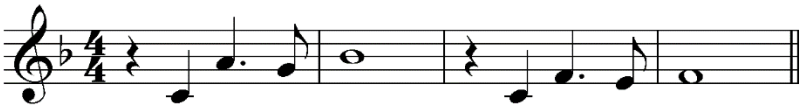

Which of the following is the song that begins with the given melody?

(1) All kinds of everything (2) Yesterday
(3) I have a dream (4) Country roads

31. Which is known as the episodical form?

(1) Binary (2) Ternary (3) Rondo (4) Sonata

32. Which of the following is a drama set to music, sung with orchestral accompaniment, and performed with scenery and costume?

(1) Lied (2) Oratorio (3) Opera (4) Symphony

33. Which of the following would best describe a musical composition for piano and orchestra?

(1) Piano concerto (2) Piano quintet (3) Piano trio (4) Piano sonata

34. Which of the following is a composition by Richard Wagner?

(1) Minute Waltz (2) Wedding March

(3) Sonata No 16 in C –K545 (4) Bridal Chorus

35. Which composer's only opera was called 'Fidelio'?

(1) Handel (2) Beethoven (3) Verdi (4) Wagner

36. Which of the following popular titles was given to the famous Austrian composer Johann Strauss II?

(1) King of Waltz (2) King of Jazz (3) Father of Symphony (4) King of Rag

37. Which of the following composers is **NOT** a jazz composer?

(1) Scott Joplin (2) Louis Armstrong (3) Duke Ellington (4) Debussy

38. How many syllables are there in this sentence?

"Love, love changes everything, hands and faces earth and sky"

(1) 10 (2) 12 (3) 14 (4) 16

39. Which of the following is a popular song from the musicals '***Joseph and the amazing technicolor dream coat'*** composed by Andrew Lloyd Webber?

(1) Any dream will do (2) My Favourite Things (3) Wouldn't it be Loverly? (4) Spoon Full of Sugar

40. Which of the following musical compositions was written in 1880, in Russia, to commemorate the Battle of Borodino?

(1) Peter and the Wolf (2) Swan Lake (4) William Tell Overture (4) 1812 Overture

*****